O.P. JINDAL SCHOOL, SAVITRI NAGAR
Assessment (2023-2024)

Class: KG-I (A/B) **MM: 20**

Subject: Maths **Time: 1Hr. 30 minutes**

Name: _____ Roll No: _____ Date: 25/09/2023

Invigilator's Sign: _____ Marks obtained: _____ Examiner's Sign: _____

Q. 1 Write numbers 1 to 20: **(1/2x 20= 10 Marks)**

T	O		T	O

Q. II

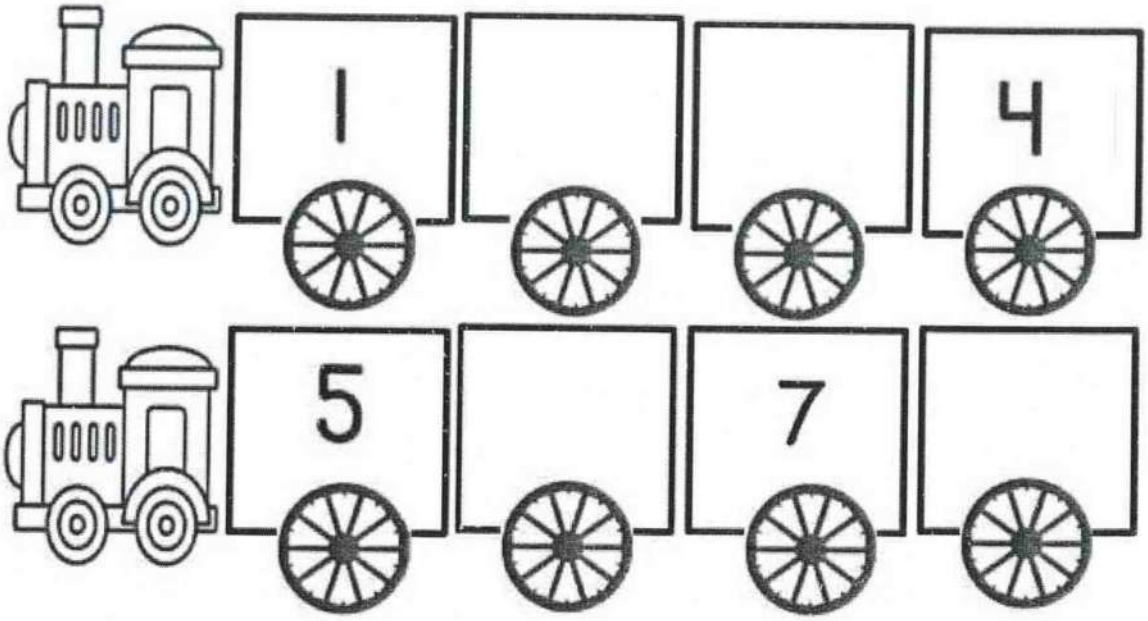

Fill in the missing numerals: **(1/2x 4= 2 Marks)**

Q. III

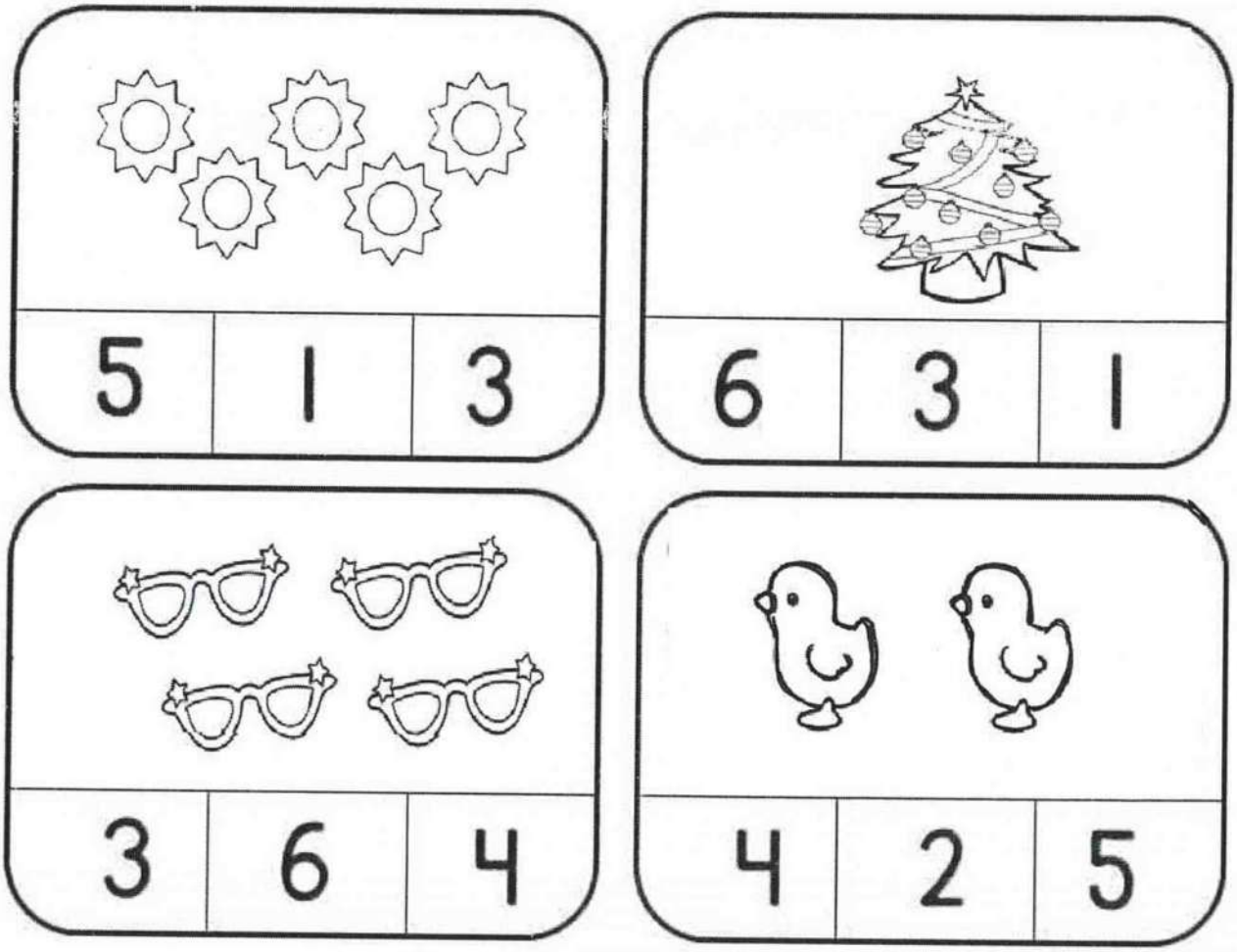

Count and circle the correct number: **(1/2x 4= 2 Marks)**

Q. IV

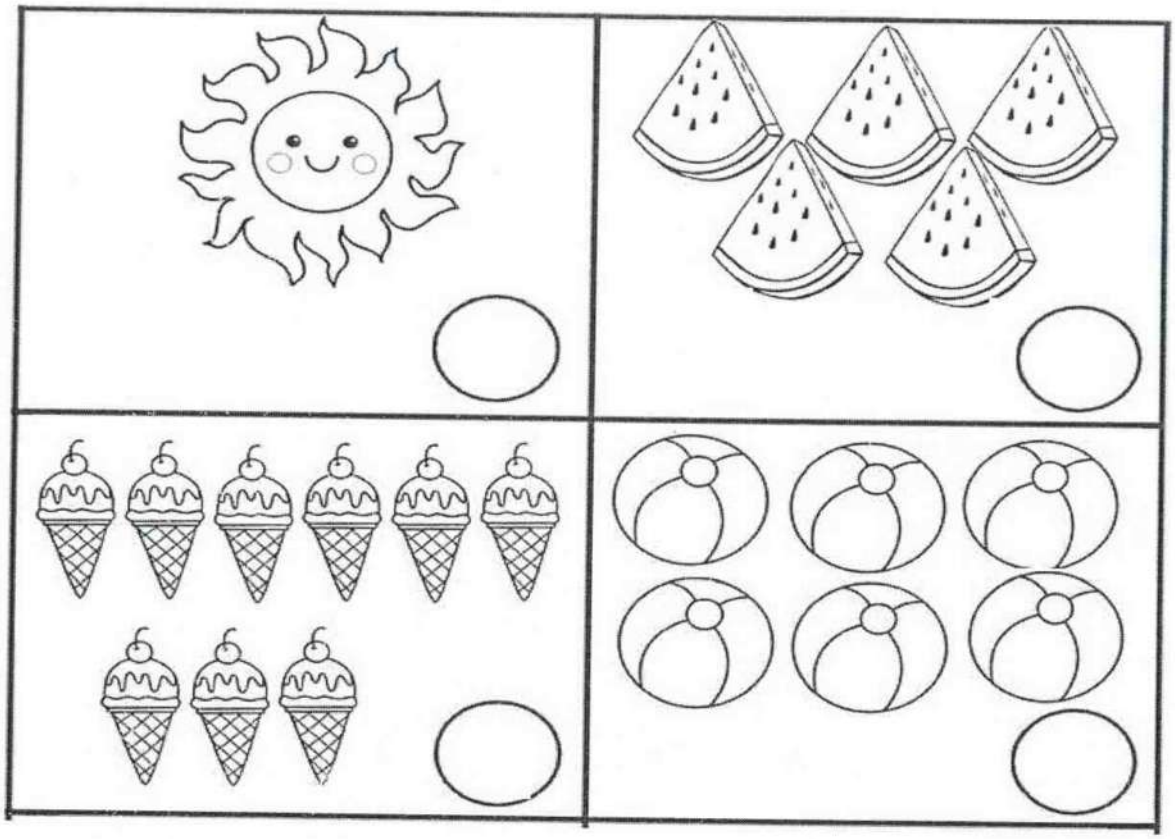

Count the objects and write the number: **(1/2x 4= 2 Marks)**

Q. V

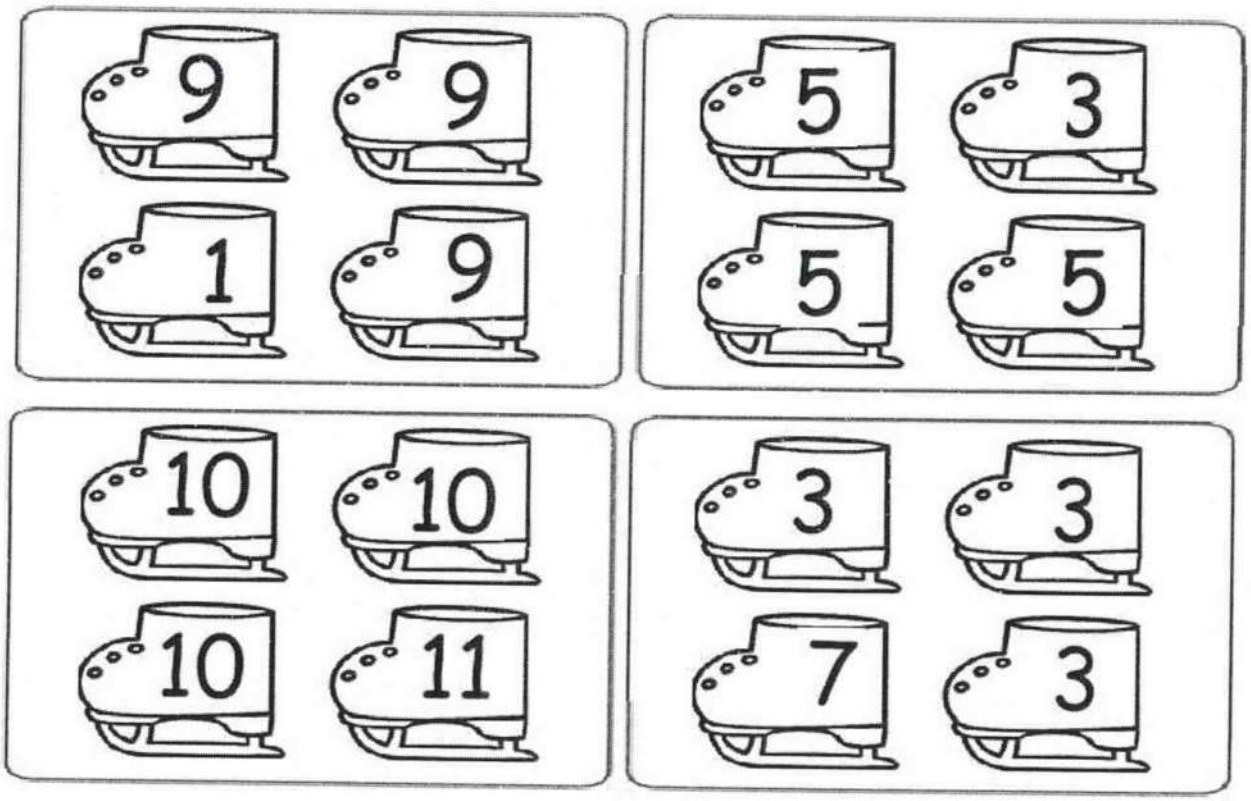

Cross the odd number out: **(1/2x 4= 2 Marks)**

Q. VI

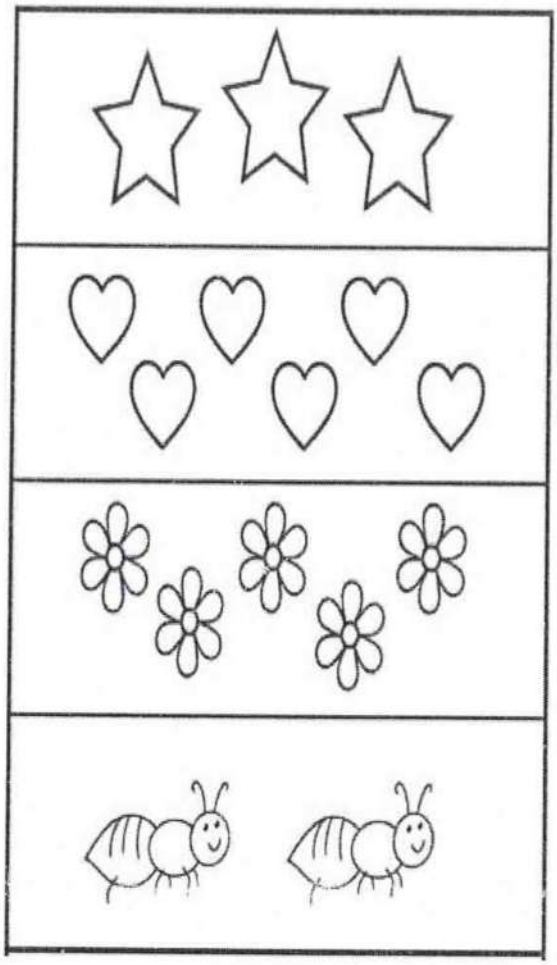

Count and match the numeral: **(1/2x 4= 2 Marks)**

6

3

2

5

xxxx